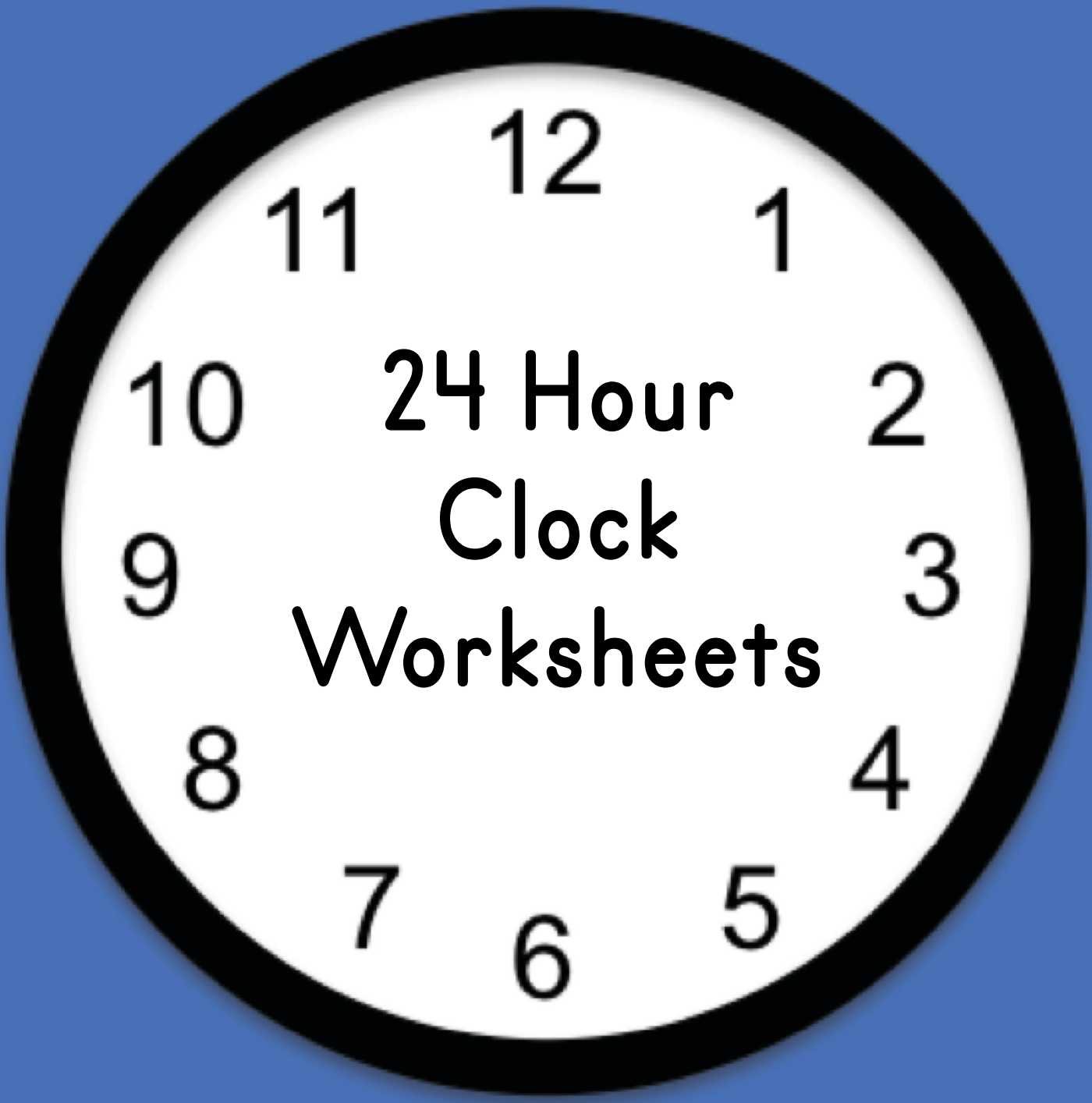

24 Hour Clock Worksheets

© Fun With Mama

© 2018 Stacey Jones at Simple Living. Creative Learning for Fun with Mama

All rights reserved. No part of this book may be reproduced, stored or transmitted in any form by any means without prior permission of the publisher.

This workbook is licensed for personal/family use only.

YOU MAY:

- Use these files for personal use only.
- Use in your personal classroom
- Download the files to your personal computer.
- Print as many copies as you would like to use for your personal use.
- Direct other to our website: https://www.funwithmama.com

YOU MAY NOT:

- Edit any of these printables.
- Share the files with anyone else.
- Store or sell them on any website.
- Claim them as your own.
- Print and sell or distribute them to others

Graphics and Fonts:

Mad Clips Factory

Let's Make a Clock

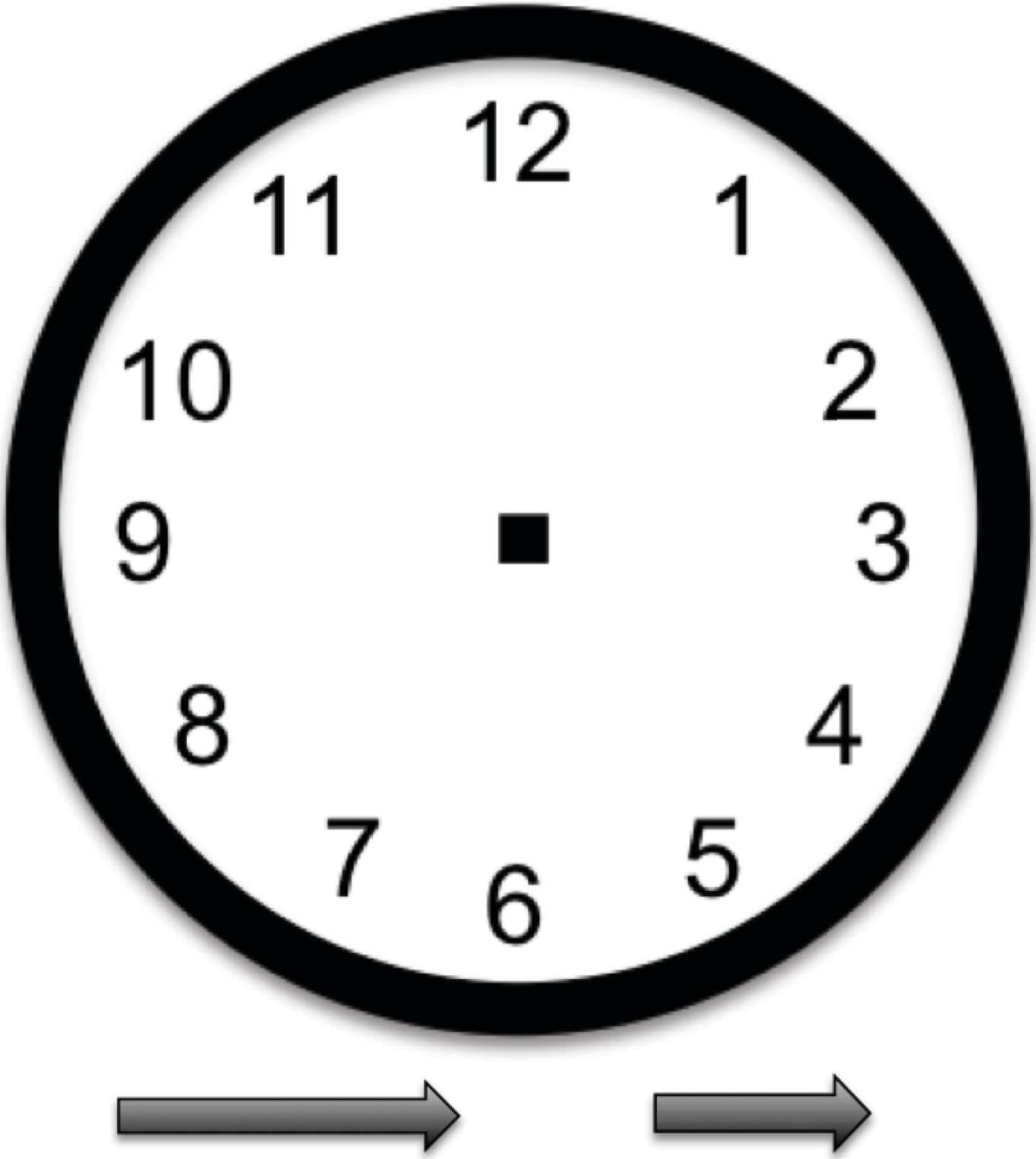

Cut out the clock and the hands. Using a brad to hold the hands in place. Use the clock to help with the activities in this pack and with learning to tell the time.

© Fun With Mama

Let's Make a Digital Clock

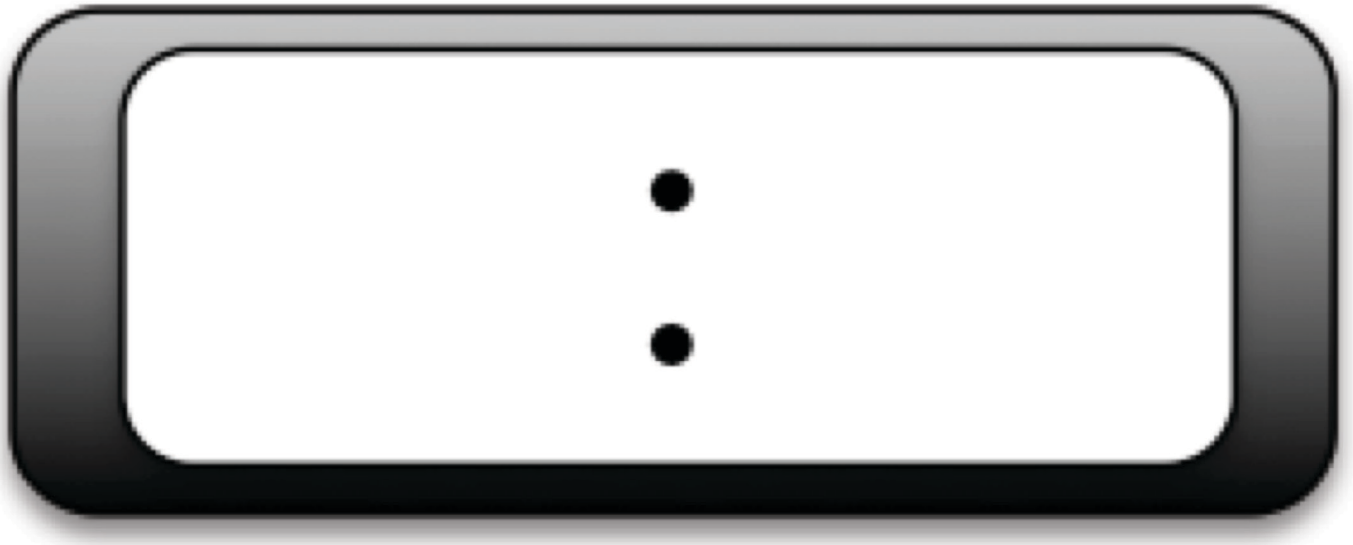

Cut out and laminate the clock and the cards below and on the next page. Place the cards on the clock to tell the time.

Minutes

15	30
45	00

© Fun With Mama

Let's Make a Digital Clock

Cut out and laminate the clock and the cards below and on the next page. Place the cards on the clock to tell the time.

12 Hours

12	1	2
3	4	5
6	7	8
9	10	11

© Fun With Mama

Let's Make a Digital Clock

Cut out and laminate the clock and the cards below and on the next page. Place the cards on the clock to tell the time.

24 Hours

01	02	03
04	05	06
07	08	09
10	11	12

© Fun With Mama

Let's Make a Digital Clock

Cut out and laminate the clock and the cards below and on the next page. Place the cards on the clock to tell the time.

24 Hours

12	13	14
15	16	17
18	19	20
21	22	23

© Fun With Mama

Let's Tell the Time ~ O'Clock

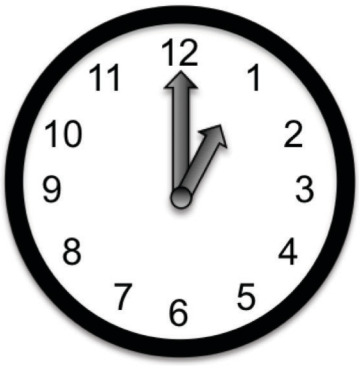

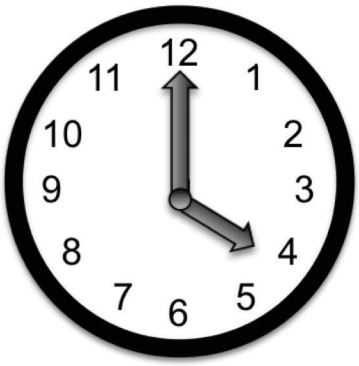

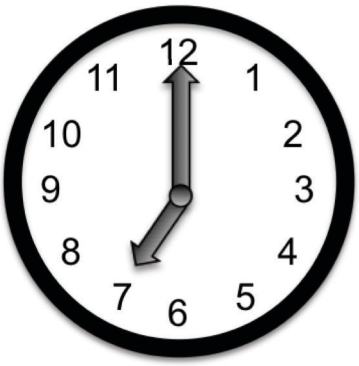

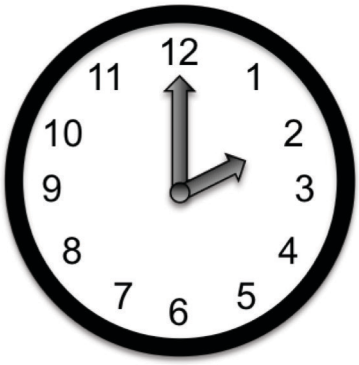

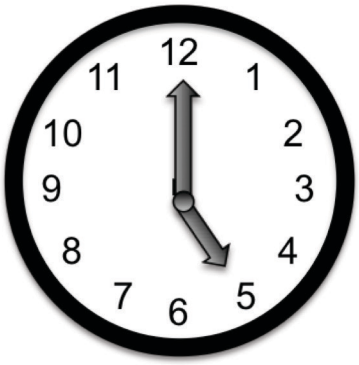

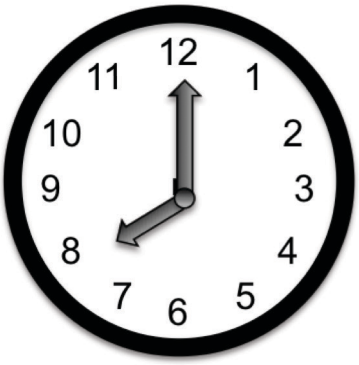

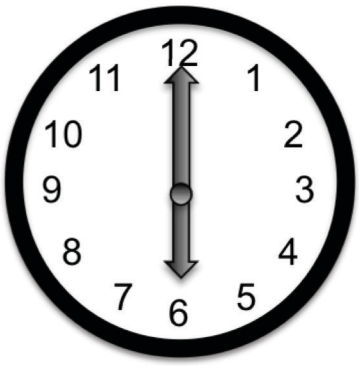

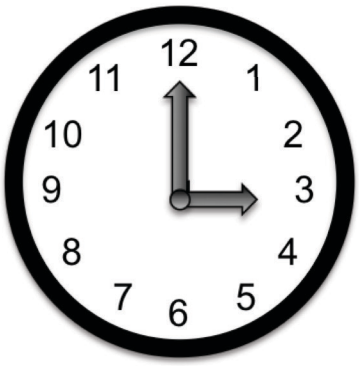

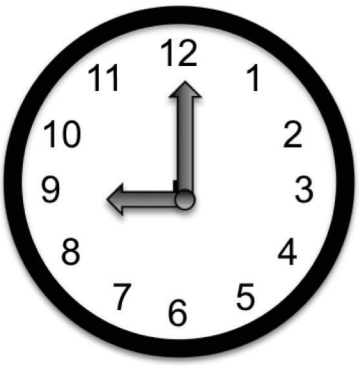

Read the time on the clocks and write it in the box below.

© Fun With Mama

Let's Tell the Time ~ O'Clock

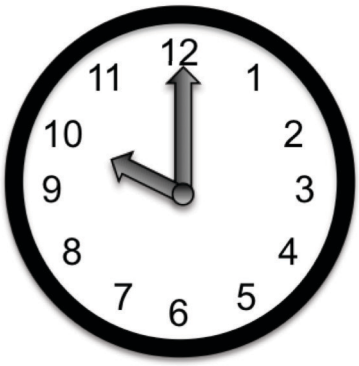

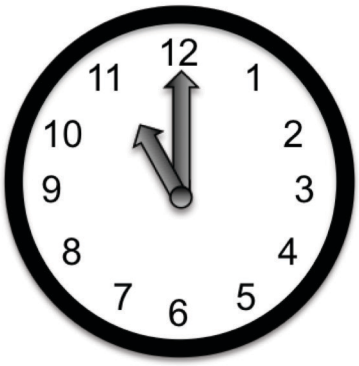

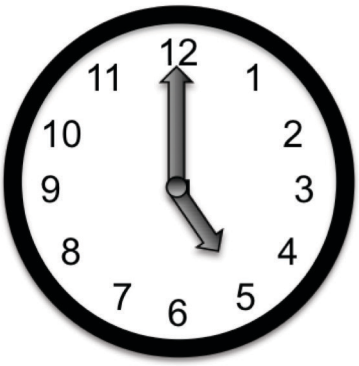

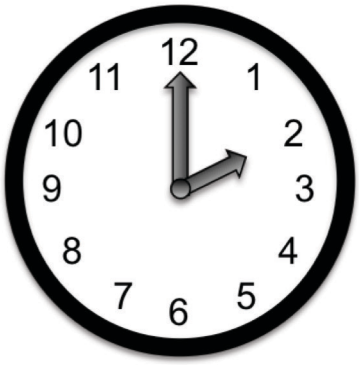

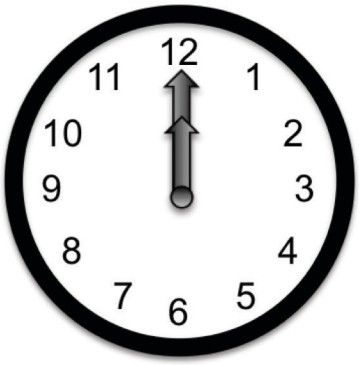

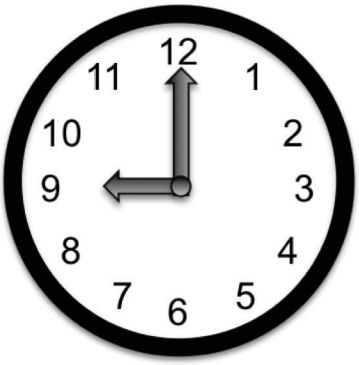

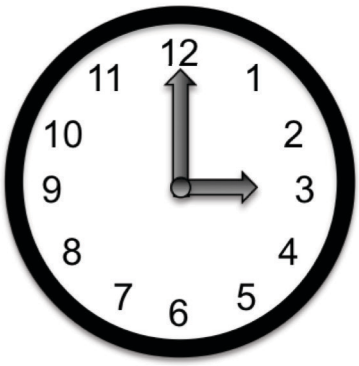

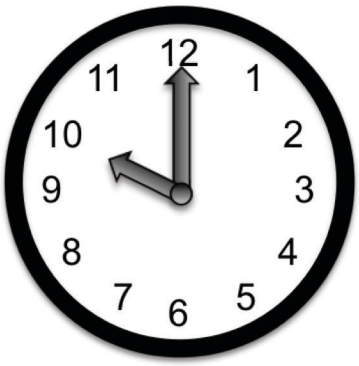

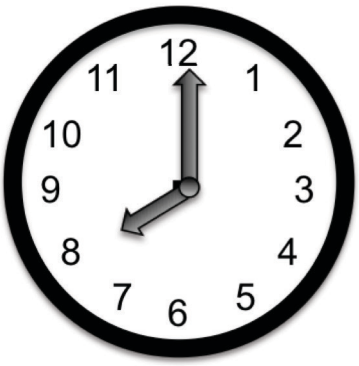

Read the time on the clocks and write it in the box below.

© Fun With Mama

Let's Tell the Time ~ Half Past

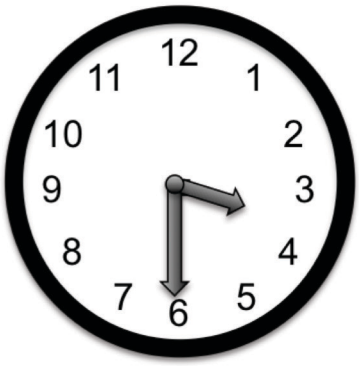

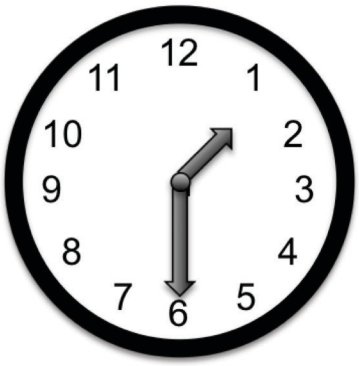

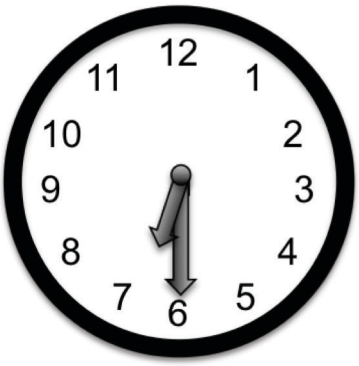

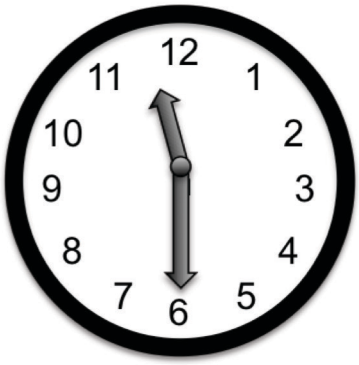

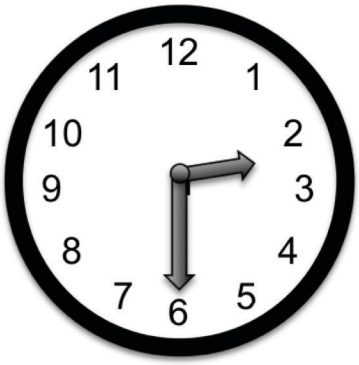

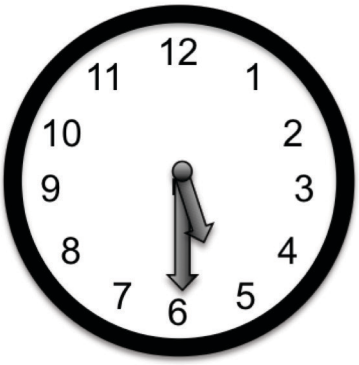

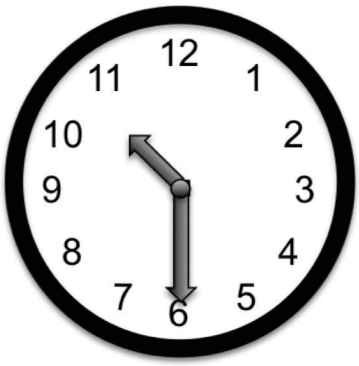

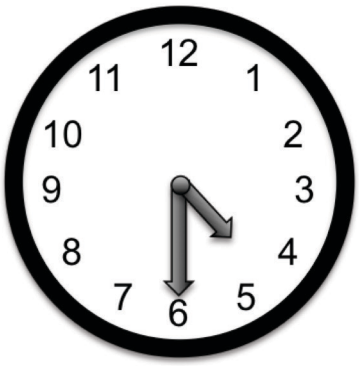

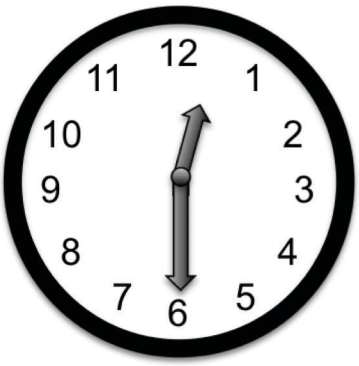

Read the time on the clocks and write it in the box below.

© Fun With Mama

Let's Tell the Time ~ Half Past

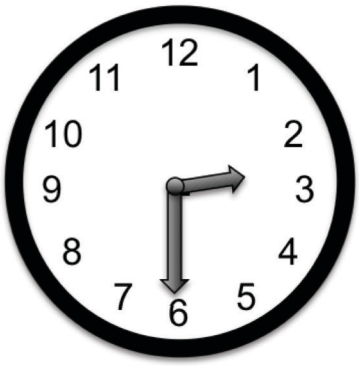

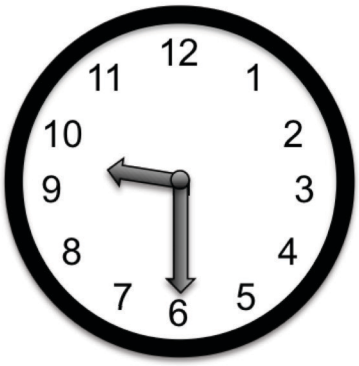

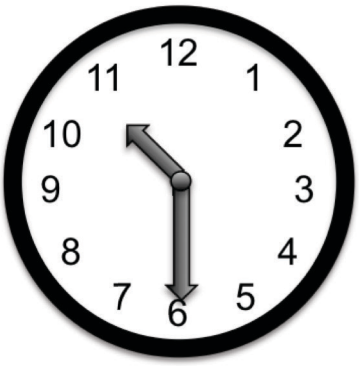

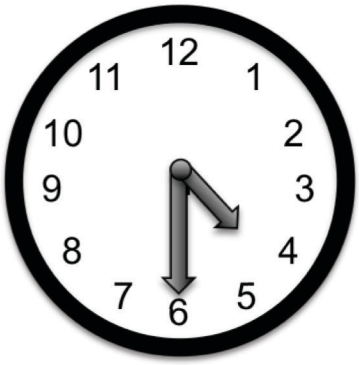

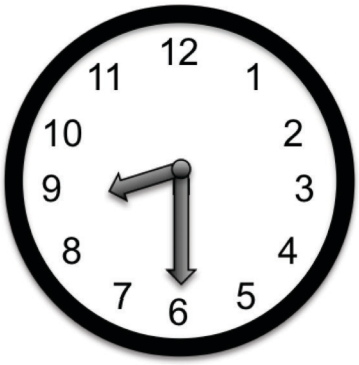

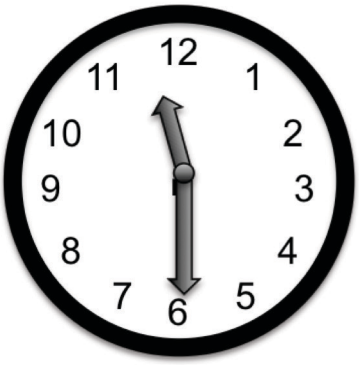

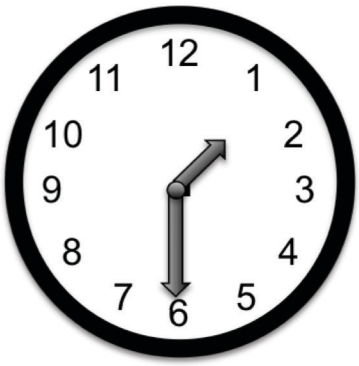

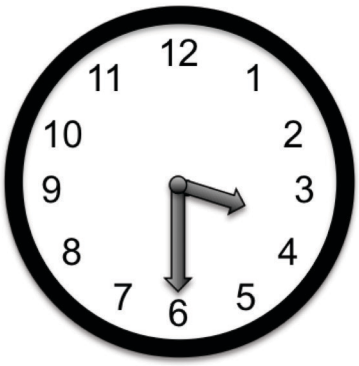

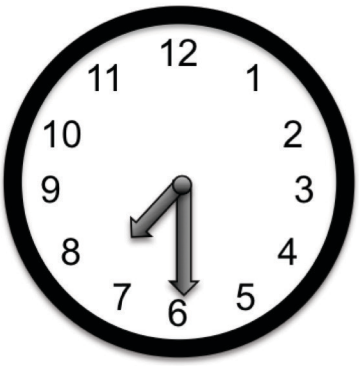

Read the time on the clocks and write it in the box below.

© Fun With Mama

Let's Tell the Time ~ Quarter Past

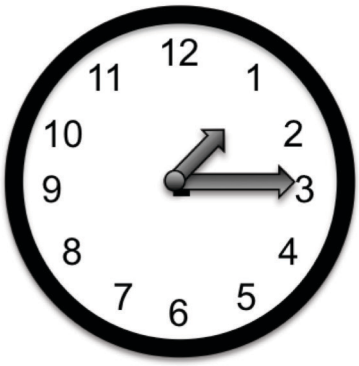

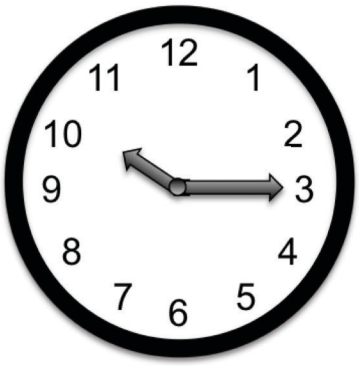

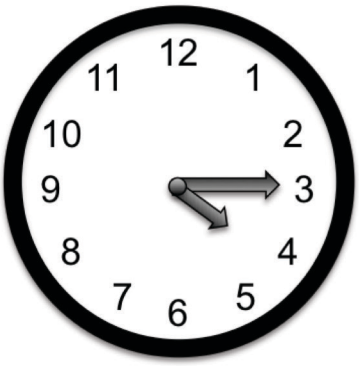

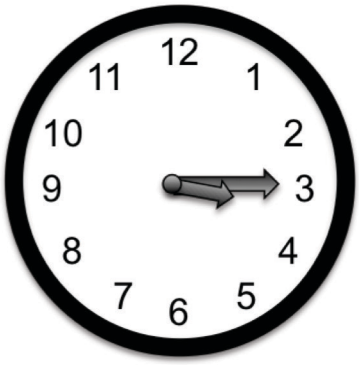

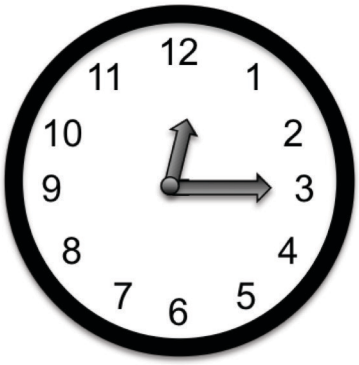

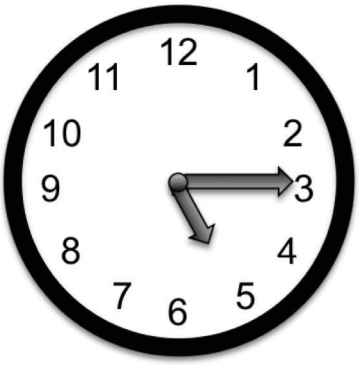

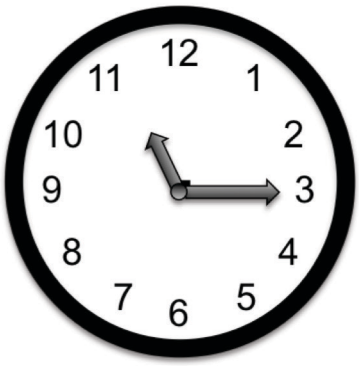

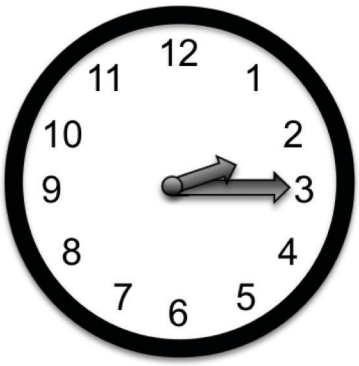

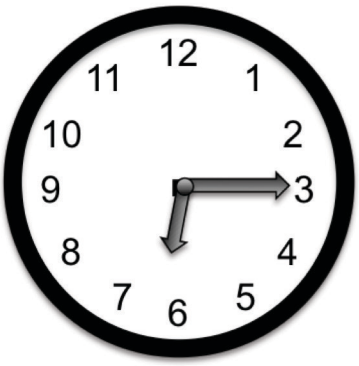

Read the time on the clocks and write it in the box below.

© Fun With Mama

Let's Tell the Time ~ Quarter Past

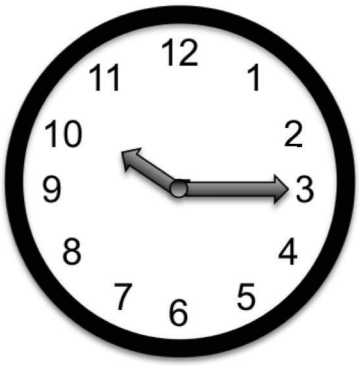

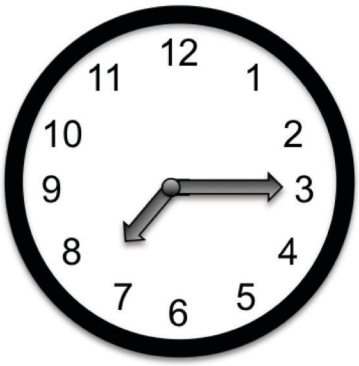

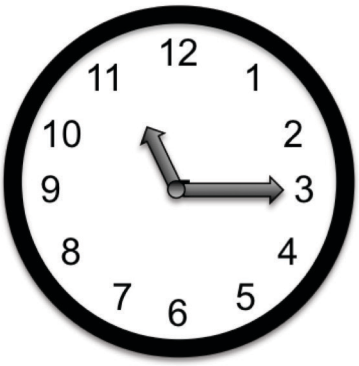

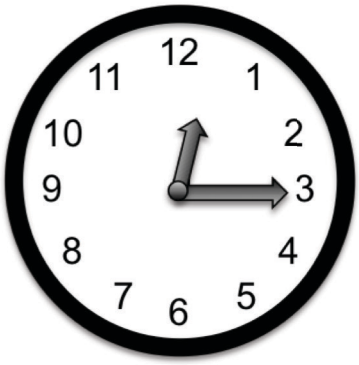

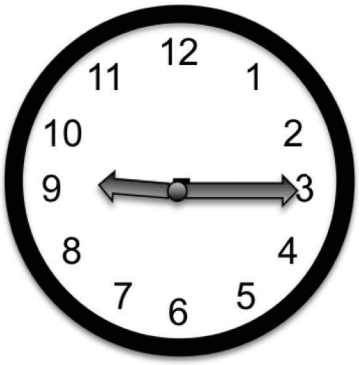

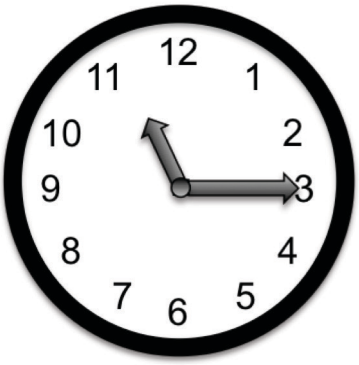

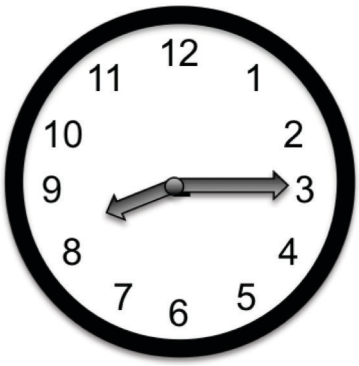

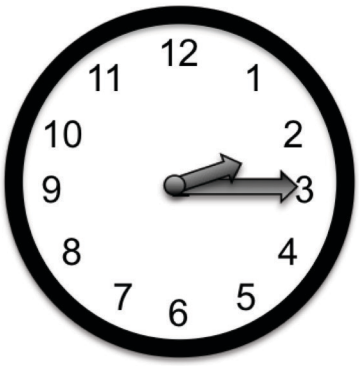

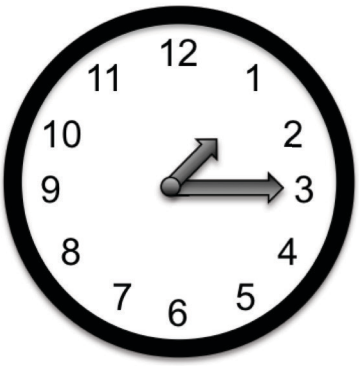

Read the time on the clocks and write it in the box below.

© Fun With Mama

Let's Tell the Time ~ Quarter To

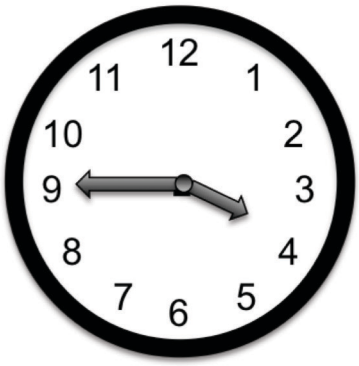

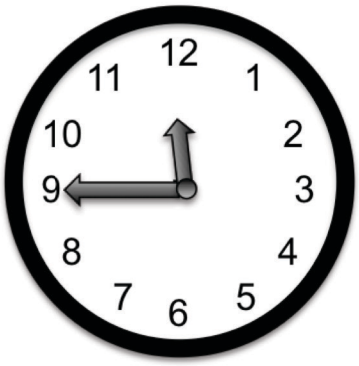

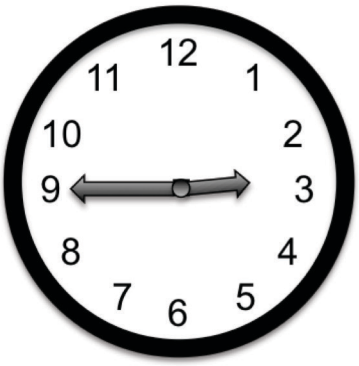

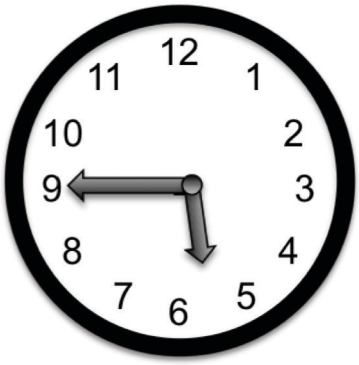

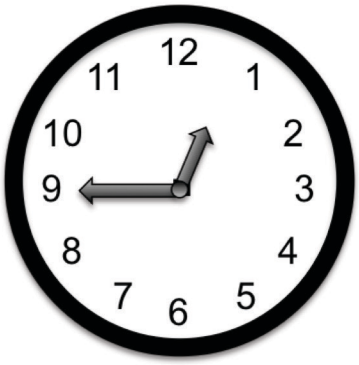

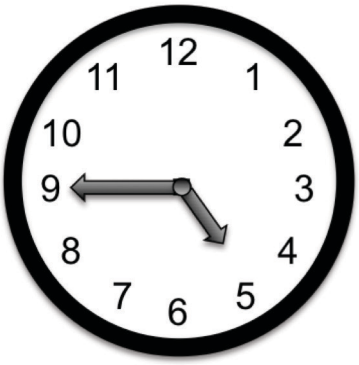

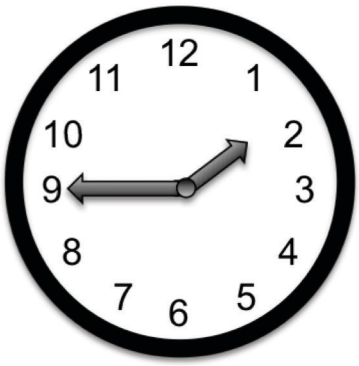

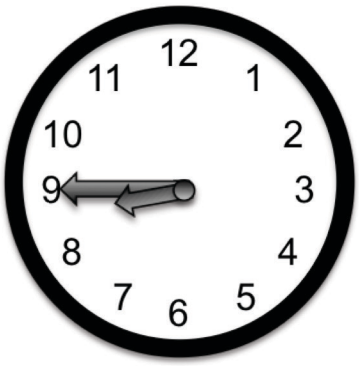

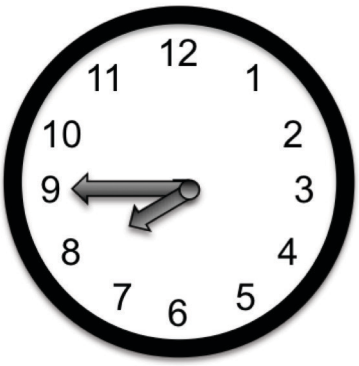

Read the time on the clocks and write it in the box below.

© Fun With Mama

Let's Tell the Time ~ Quarter To

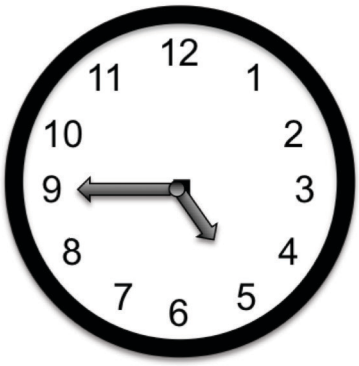

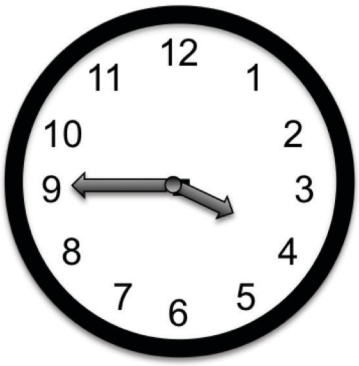

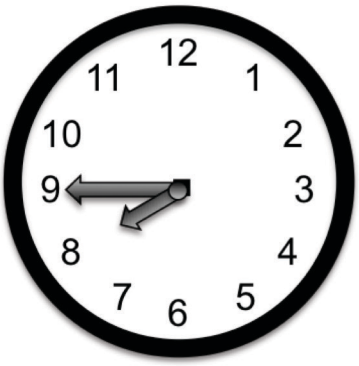

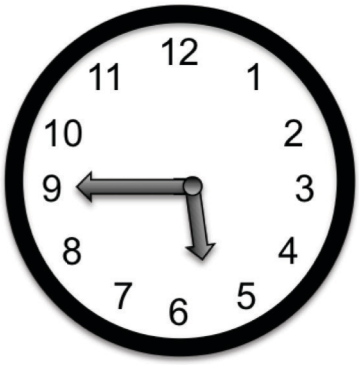

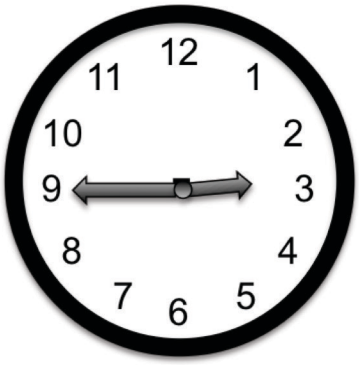

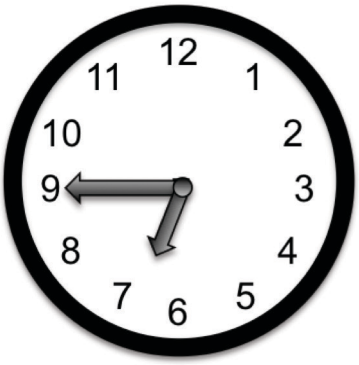

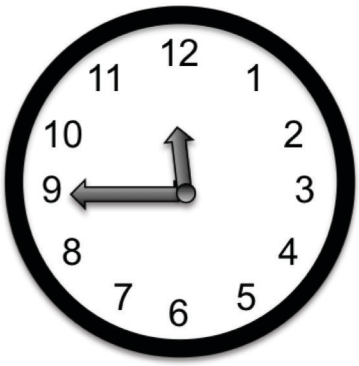

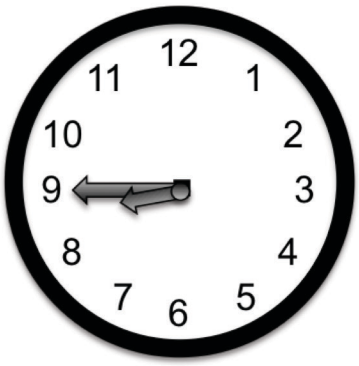

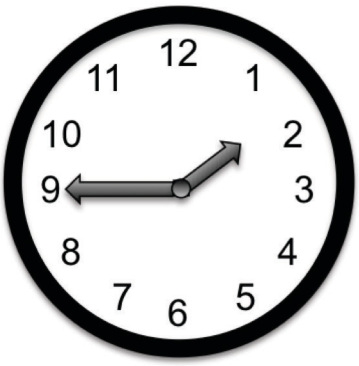

Read the time on the clocks and write it in the box below.

© Fun With Mama

Let's Tell the Time ~ O'Clock

Read the time on the digital clock and draw the hands on the analogue clock.

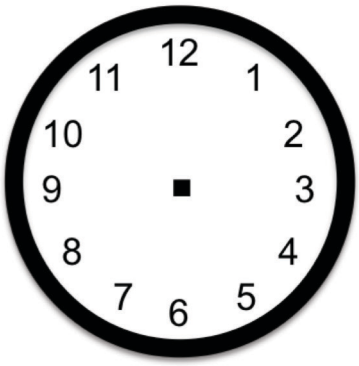

12:00

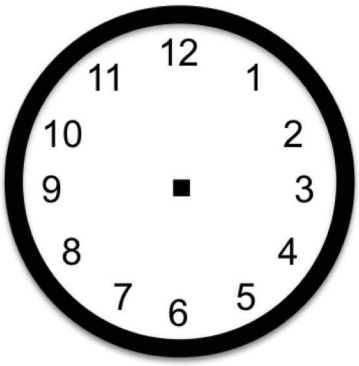

7:00

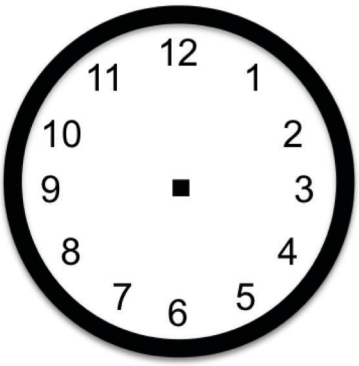

4:00

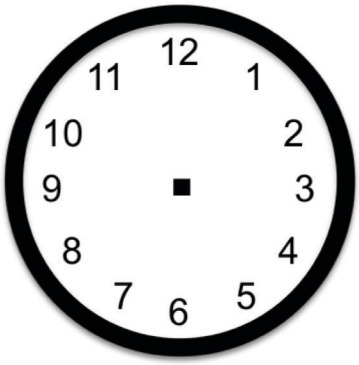

5:00

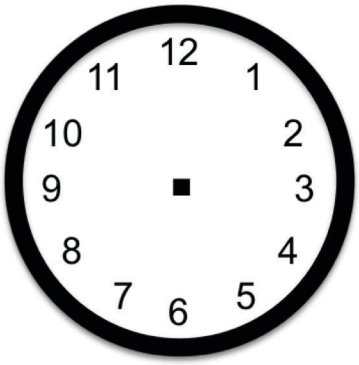

11:00

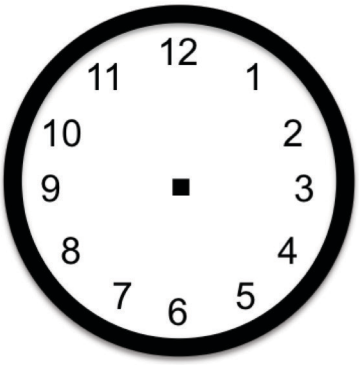

9:00

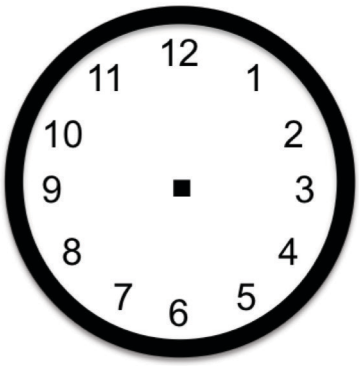

3:00

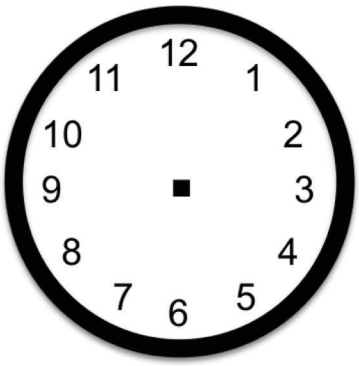

1:00

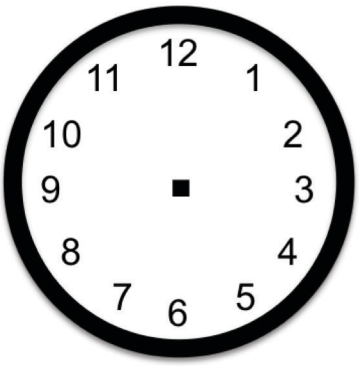

10:00

© Fun With Mama

Let's Tell the Time ~ O'Clock

Read the time on the digital clock and draw the hands on the analogue clock.

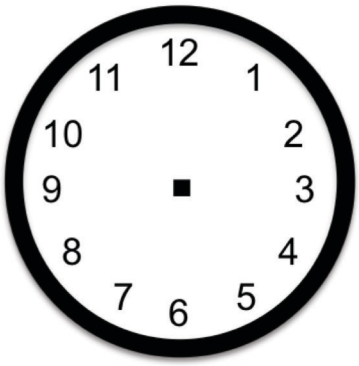

1:00

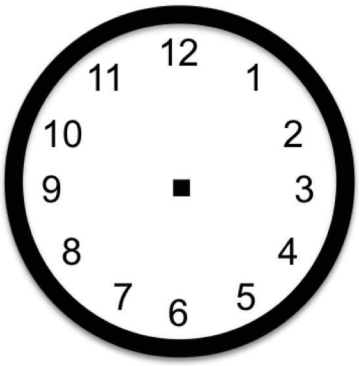

3:00

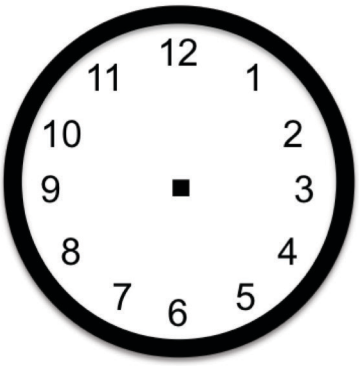

9:00

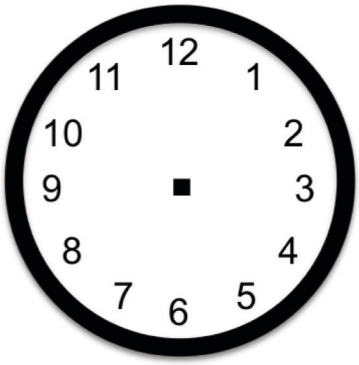

11:00

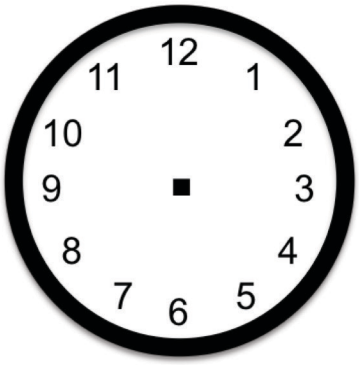

5:00

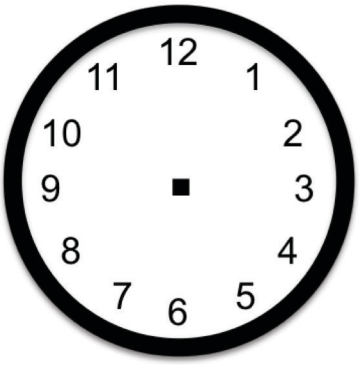

6:00

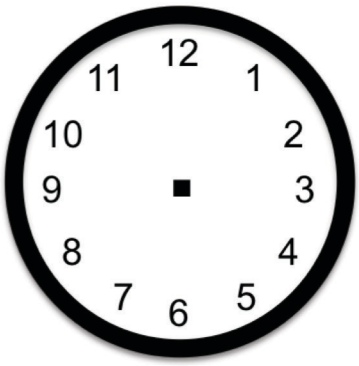

10:00

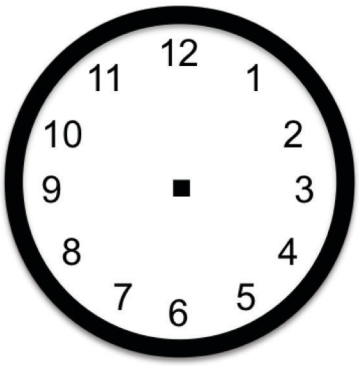

8:00

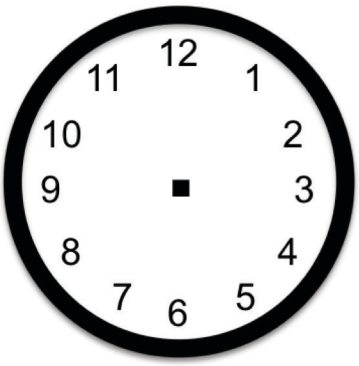

12:00

© Fun With Mama

Let's Tell the Time ~ Half Past

Read the time on the digital clock and draw the hands on the analogue clock.

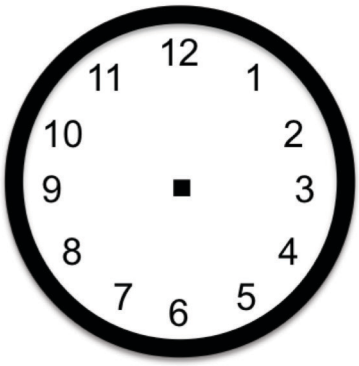

11:30

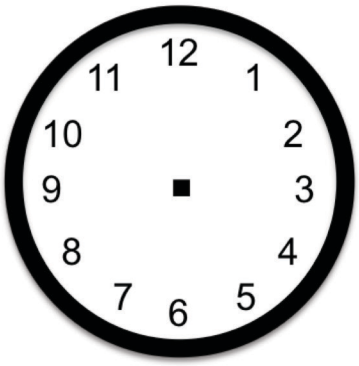

4:30

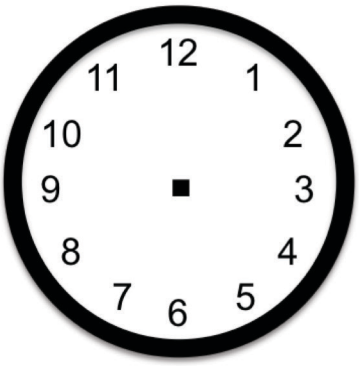

9:30

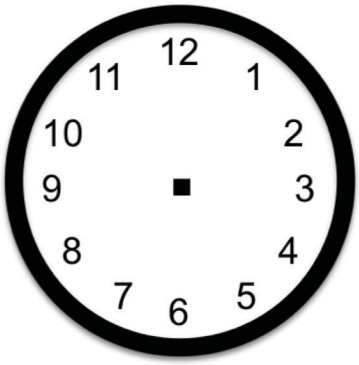

2:30

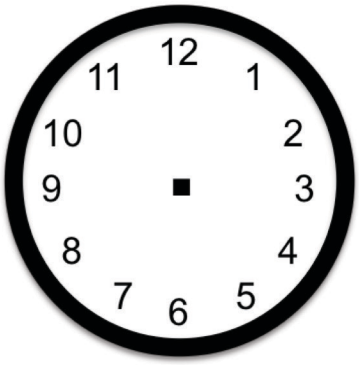

8:30

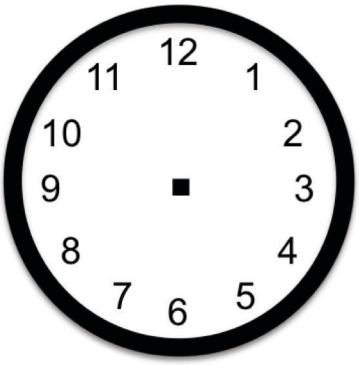

6:30

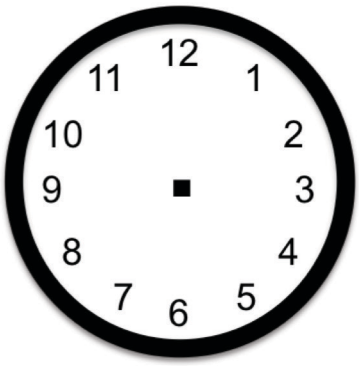

3:30

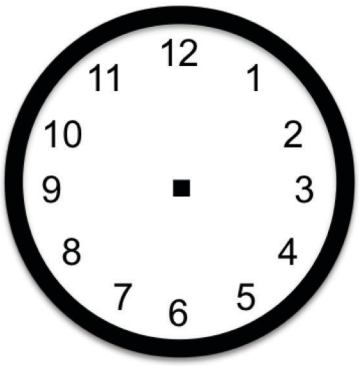

5:30

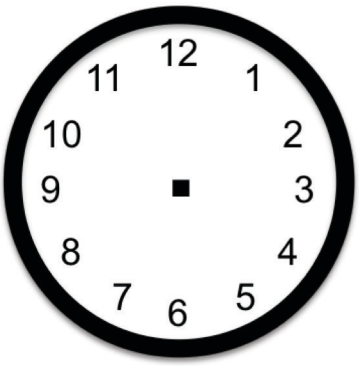

1:30

© Fun With Mama

Let's Tell the Time ~ Half Past

Read the time on the digital clock and draw the hands on the analogue clock.

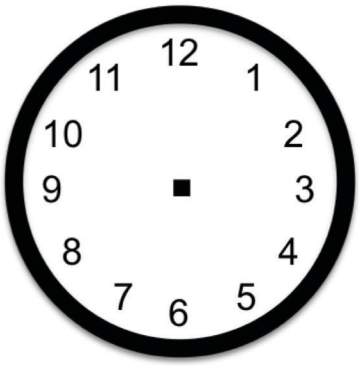

1:30

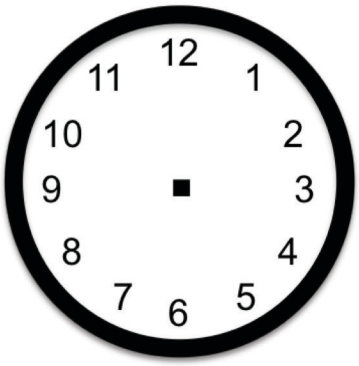

6:30

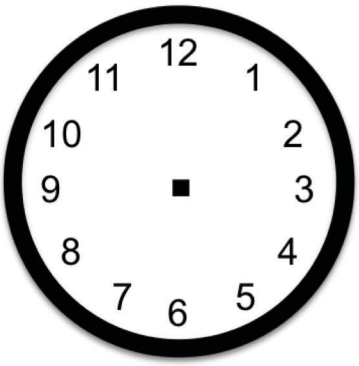

3:30

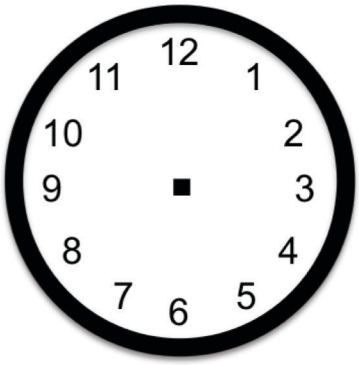

4:30

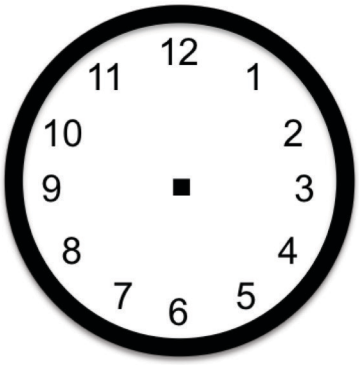

10:30

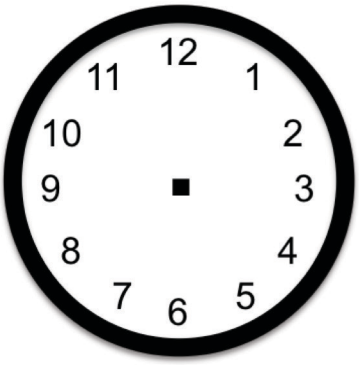

11:30

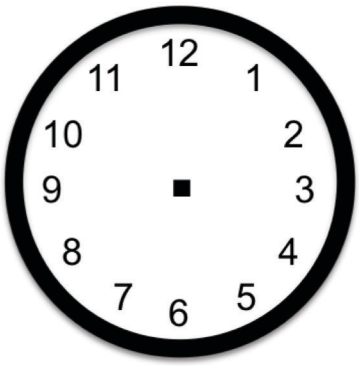

12:30

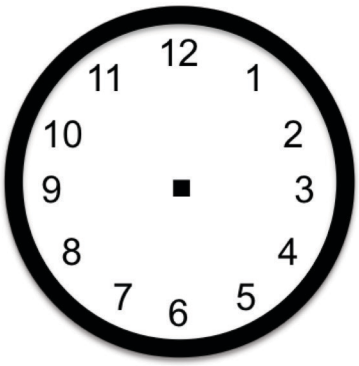

7:30

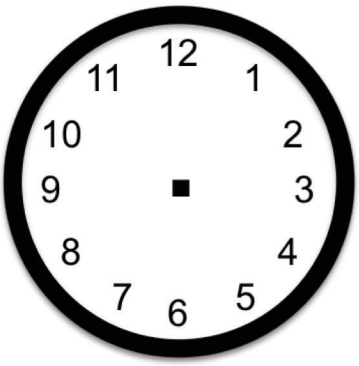

2:30

© Fun With Mama

Let's Tell the Time ~ Quarter Past

Read the time on the digital clock and draw the hands on the analogue clock.

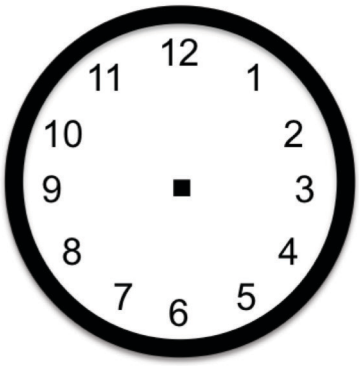

12:15

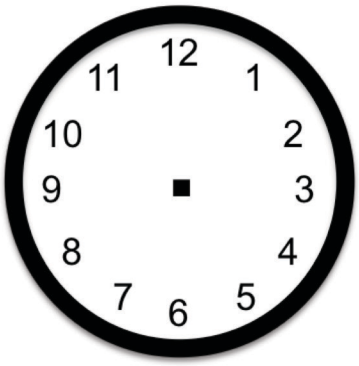

10:15

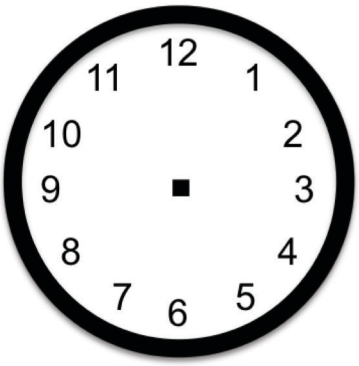

11:15

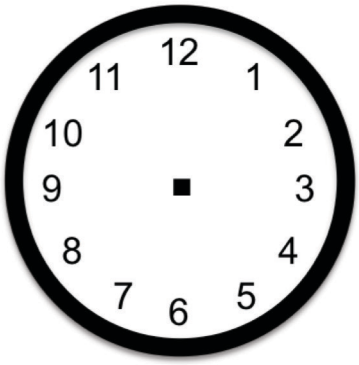

9:15

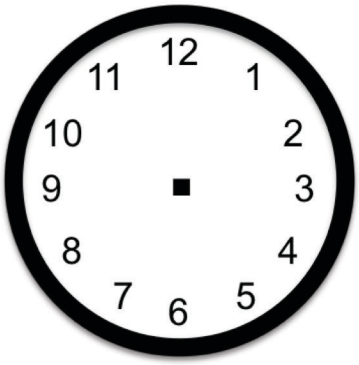

3:15

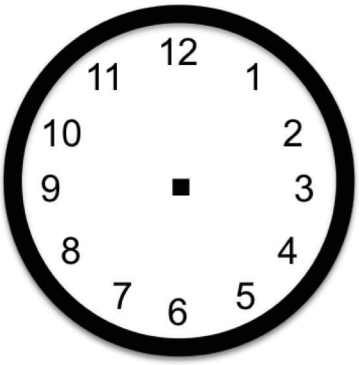

1:15

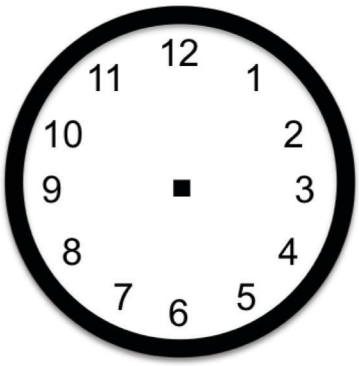

6:15

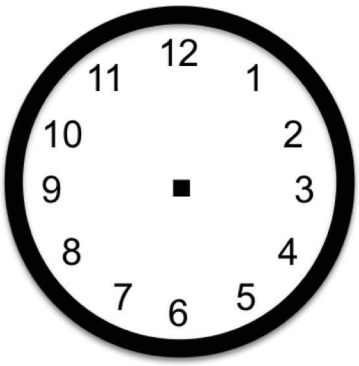

2:15

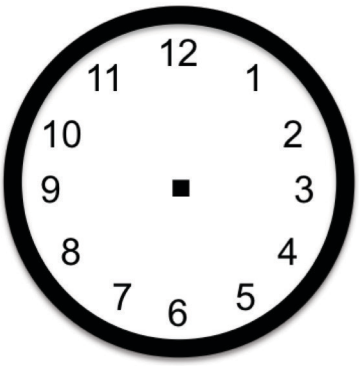

4:15

© Fun With Mama

Let's Tell the Time ~ Quarter Past

Read the time on the digital clock and draw the hands on the analogue clock.

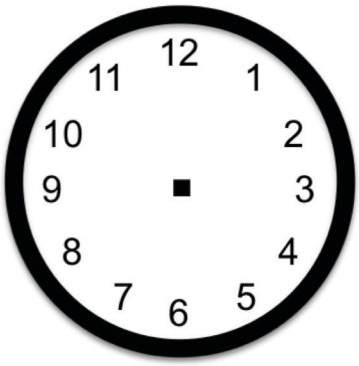

9:15

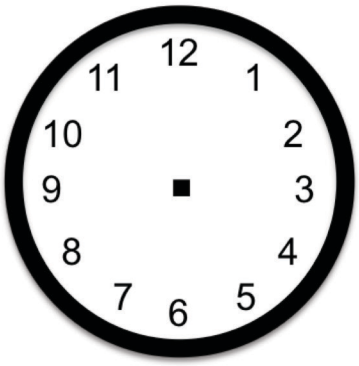

6:15

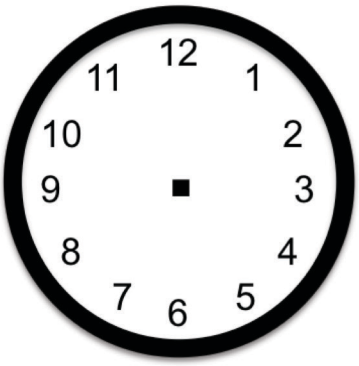

11:15

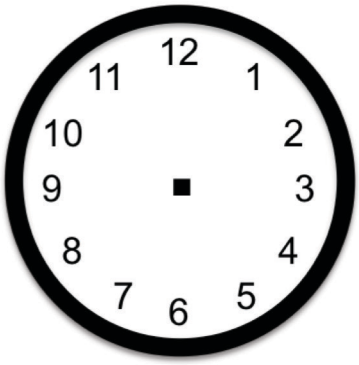

12:15

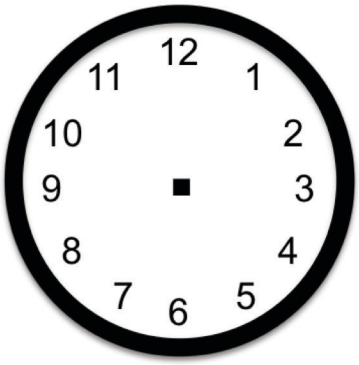

8:15

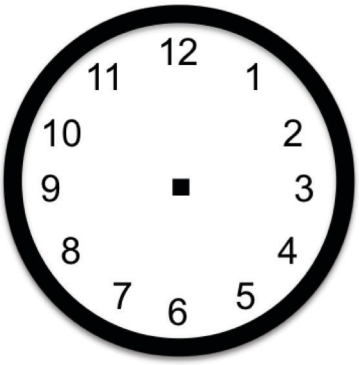

5:15

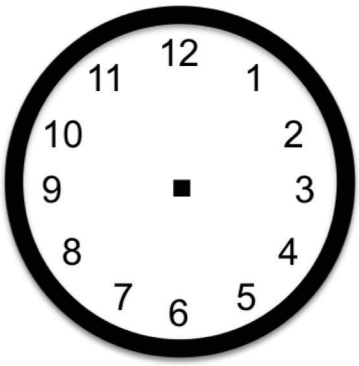

2:15

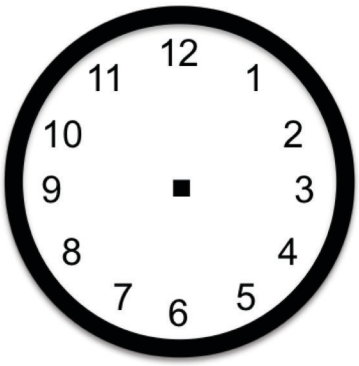

10:15

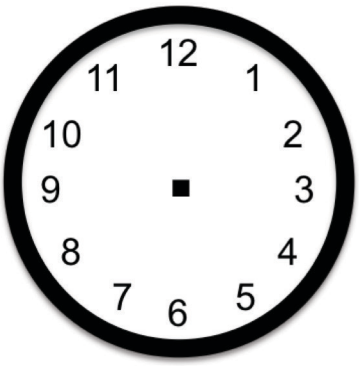

7:15

© Fun With Mama

Let's Tell the Time ~ Quarter To

Read the time on the digital clock and draw the hands on the analogue clock.

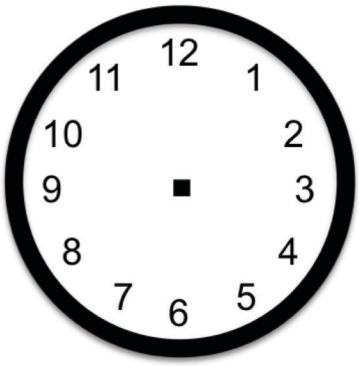

11:45

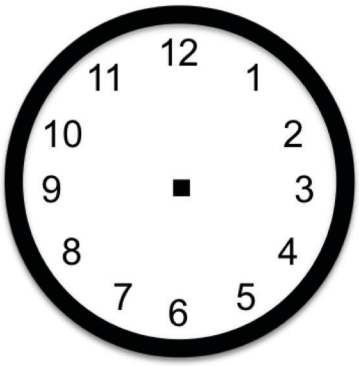

2:45

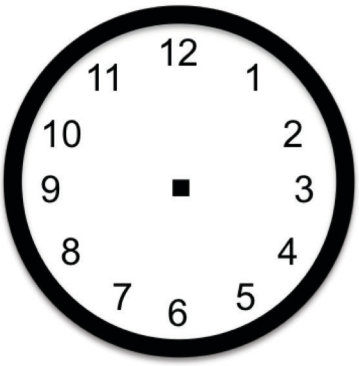

4:45

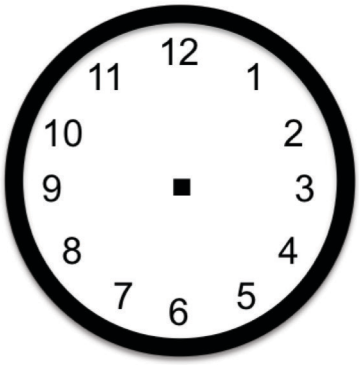

3:45

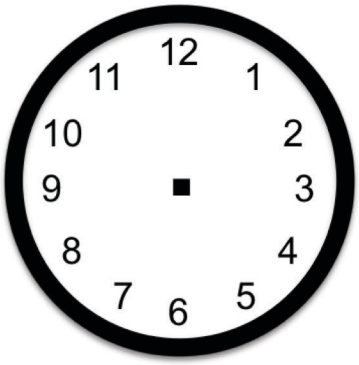

12:45

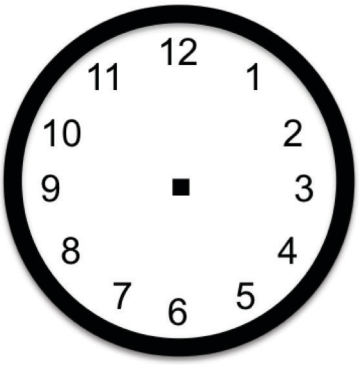

1:45

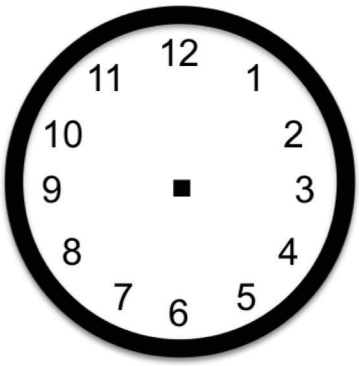

8:45

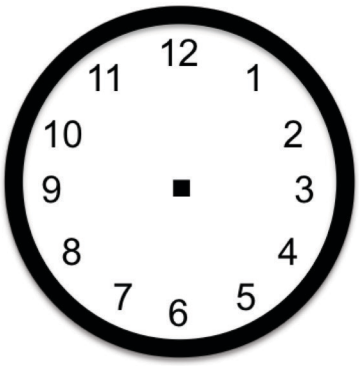

5:45

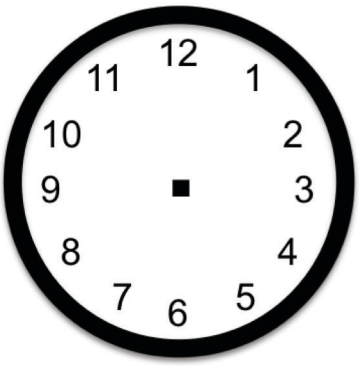

7:45

© Fun With Mama

Let's Tell the Time ~ Quarter To

Read the time on the digital clock and draw the hands on the analogue clock.

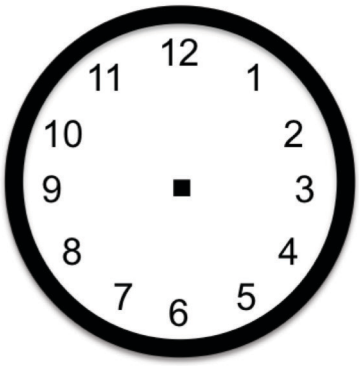

9:45

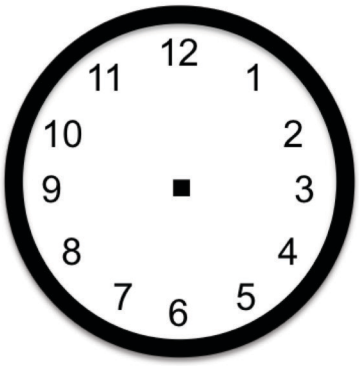

11:45

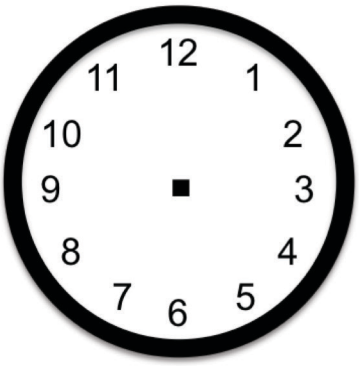

4:45

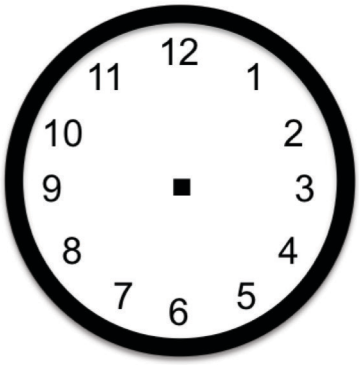

3:45

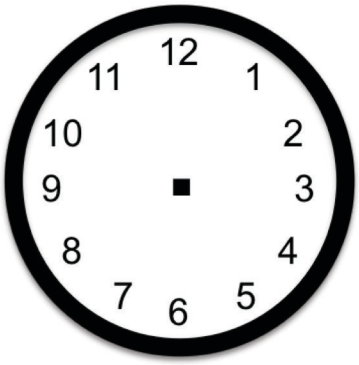

6:45

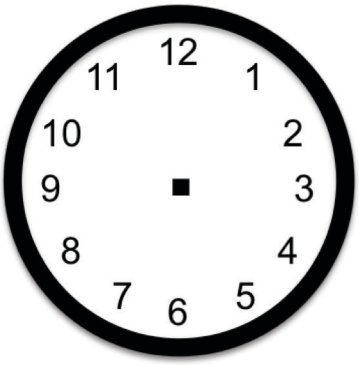

3:45

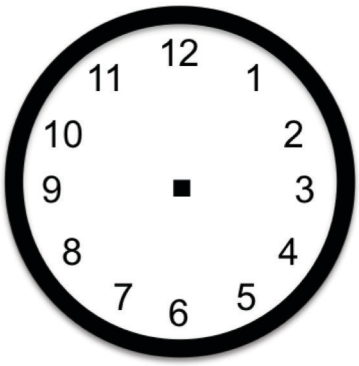

12:45

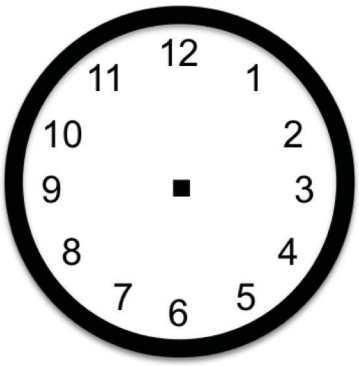

1:45

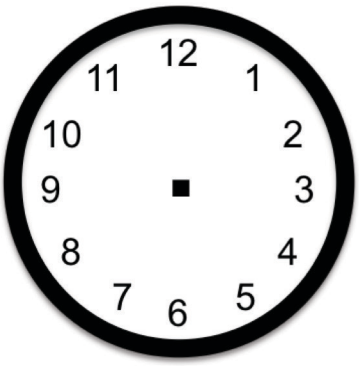

10:45

© Fun With Mama

Converting 12 Hour to 24 Hour

The 24 hour clock does not have am and pm times like the 12 hour clock.

To change the am time to 24 hour time, you don't have to do anything, except add a zero before a single hour digit.

12 Hour Time = 1:00am — 24 Hour Time = 01:00
12 Hour Time = 10:00 am — 24 Hour Time = 10:00

To change the pm time to 24 hour time, you add 12 to the hour, except for 12:00pm. This one stays the same.

12 Hour Time = 3:00pm — 24 Hour Time = 15:00
12 Hour Time = 10:00pm — 24 Hour Time = 22:00

Convert the times below to 24 Hour Times.

12 Hour	24 Hour
1:00am	
3:00pm	
10:00am	
4:00pm	
6:00am	
8:00pm	
1:30pm	
7:15pm	

12 Hour	24 Hour
12:00pm	
5:45pm	
6:00pm	
2:15am	
9:45pm	
11:15pm	
10:45am	
2:00pm	

© Fun With Mama

12 Hour and 24 Hour

Convert the 24 Hour Times below to 12 Hour Times, then draw the time on the clock.

13:00

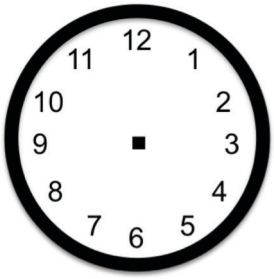

_____

14:00

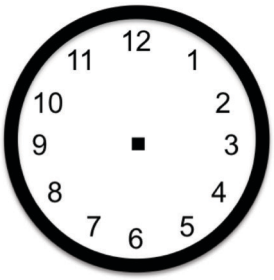

_____

17:00

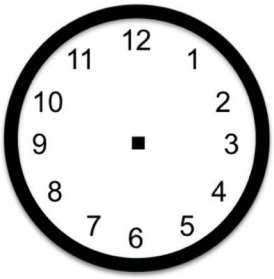

_____

20:00

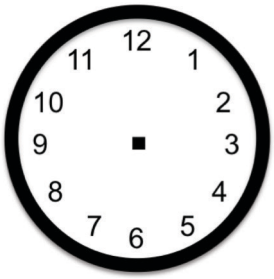

_____

22:00

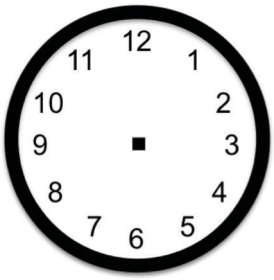

_____

16:00

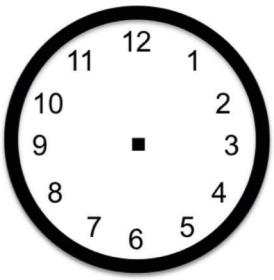

_____

© Fun With Mama

12 Hour and 24 Hour

Convert the 24 Hour Times below to 12 Hour Times, then draw the time on the clock.

12:00

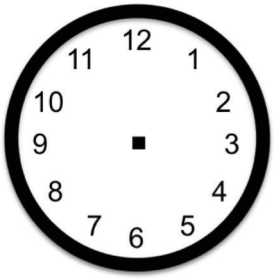

_____

15:00

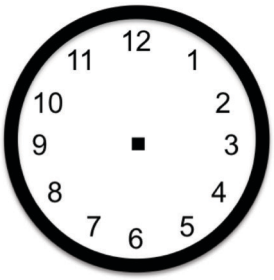

_____

19:00

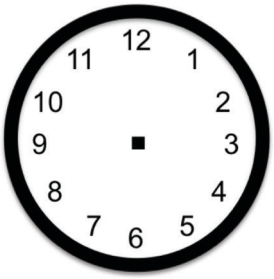

_____

18:00

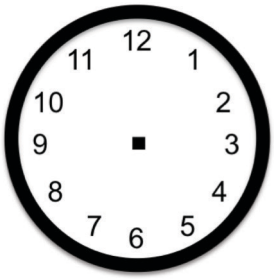

_____

20:00

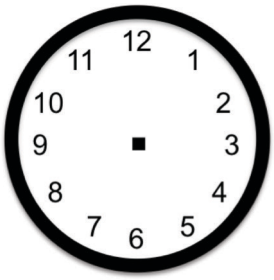

_____

21:00

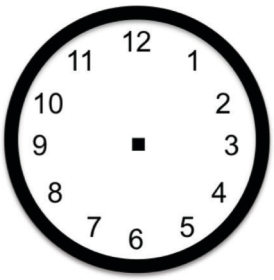

_____

© Fun With Mama

24 Hour Time

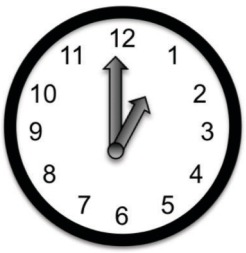

Fill in the missing times.

01 : 00

13 : 00

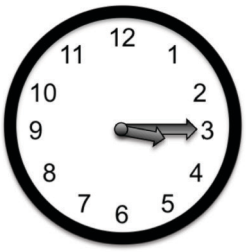

: :

: :

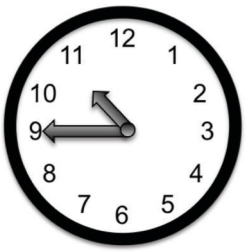

: :

: :

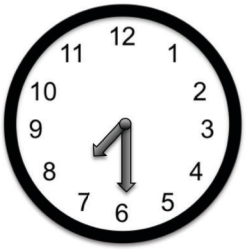

: :

: :

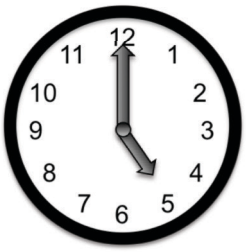

: :

: :

© Fun With Mama

24 Hour Time

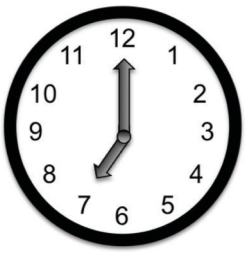

Fill in the missing times.

07 : 00

19 : 00

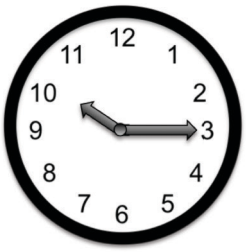

:

:

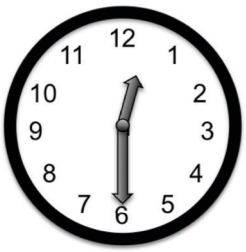

:

:

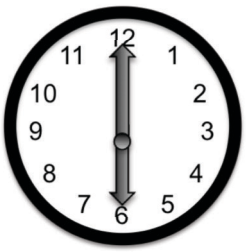

:

:

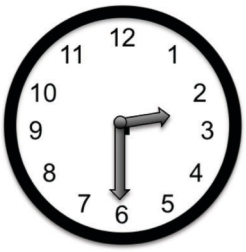

:

:

© Fun With Mama

Time Bookmarks

12 Hour Time	24 Hour Time
Midnight 12:00	Midnight 00:00
1:00 am	01:00
2:00 am	02:00
3:00 am	03:00
4:00 am	04:00
5:00 am	05:00
6:00 am	06:00
7:00 am	07:00
8:00 am	08:00
9:00 am	09:00
10:00 am	10:00
11:00 am	11:00
Noon 12:00 pm	Noon 12:00
1:00 pm	13:00
2:00 pm	14:00
3:00 pm	15:00
4:00 pm	16:00
5:00 pm	17:00
6:00 pm	18:00
7:00 pm	19:00
8:00 pm	20:00
9:00 pm	21:00
10:00 pm	22:00
11:00 pm	23:00
Midnight 12:00	Midnight 00:00

12 Hour Time	24 Hour Time
Midnight 12:00	Midnight 00:00
1:00 am	01:00
2:00 am	02:00
3:00 am	03:00
4:00 am	04:00
5:00 am	05:00
6:00 am	06:00
7:00 am	07:00
8:00 am	08:00
9:00 am	09:00
10:00 am	10:00
11:00 am	11:00
Noon 12:00 pm	Noon 12:00
1:00 pm	13:00
2:00 pm	14:00
3:00 pm	15:00
4:00 pm	16:00
5:00 pm	17:00
6:00 pm	18:00
7:00 pm	19:00
8:00 pm	20:00
9:00 pm	21:00
10:00 pm	22:00
11:00 pm	23:00
Midnight 12:00	Midnight 00:00

© Fun With Mama

Time Bookmarks

12 Hour Time	24 Hour Time
Midnight 12:00	Midnight 00:00
1:00 am	01:00
2:00 am	02:00
3:00 am	03:00
4:00 am	04:00
5:00 am	05:00
6:00 am	06:00
7:00 am	07:00
8:00 am	08:00
9:00 am	09:00
10:00 am	10:00
11:00 am	11:00
Noon 12:00 pm	Noon 12:00
1:00 pm	13:00
2:00 pm	14:00
3:00 pm	15:00
4:00 pm	16:00
5:00 pm	17:00
6:00 pm	18:00
7:00 pm	19:00
8:00 pm	20:00
9:00 pm	21:00
10:00 pm	22:00
11:00 pm	23:00
Midnight 12:00	Midnight 00:00

12 Hour Time	24 Hour Time
Midnight 12:00	Midnight 00:00
1:00 am	01:00
2:00 am	02:00
3:00 am	03:00
4:00 am	04:00
5:00 am	05:00
6:00 am	06:00
7:00 am	07:00
8:00 am	08:00
9:00 am	09:00
10:00 am	10:00
11:00 am	11:00
Noon 12:00 pm	Noon 12:00
1:00 pm	13:00
2:00 pm	14:00
3:00 pm	15:00
4:00 pm	16:00
5:00 pm	17:00
6:00 pm	18:00
7:00 pm	19:00
8:00 pm	20:00
9:00 pm	21:00
10:00 pm	22:00
11:00 pm	23:00
Midnight 12:00	Midnight 00:00

© Fun With Mama